ORDINALS

What position am I ?

Jennifer McNair, Kindergarten

Let us count how many shapes we have!

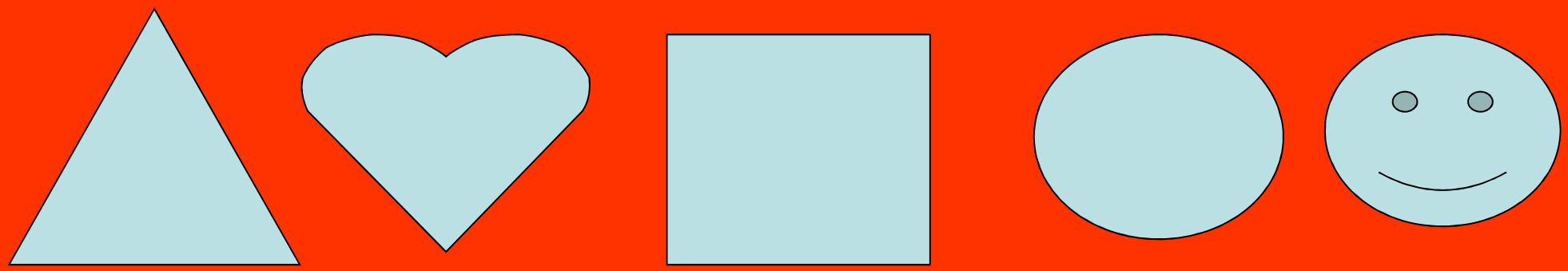

We have 5 shapes!

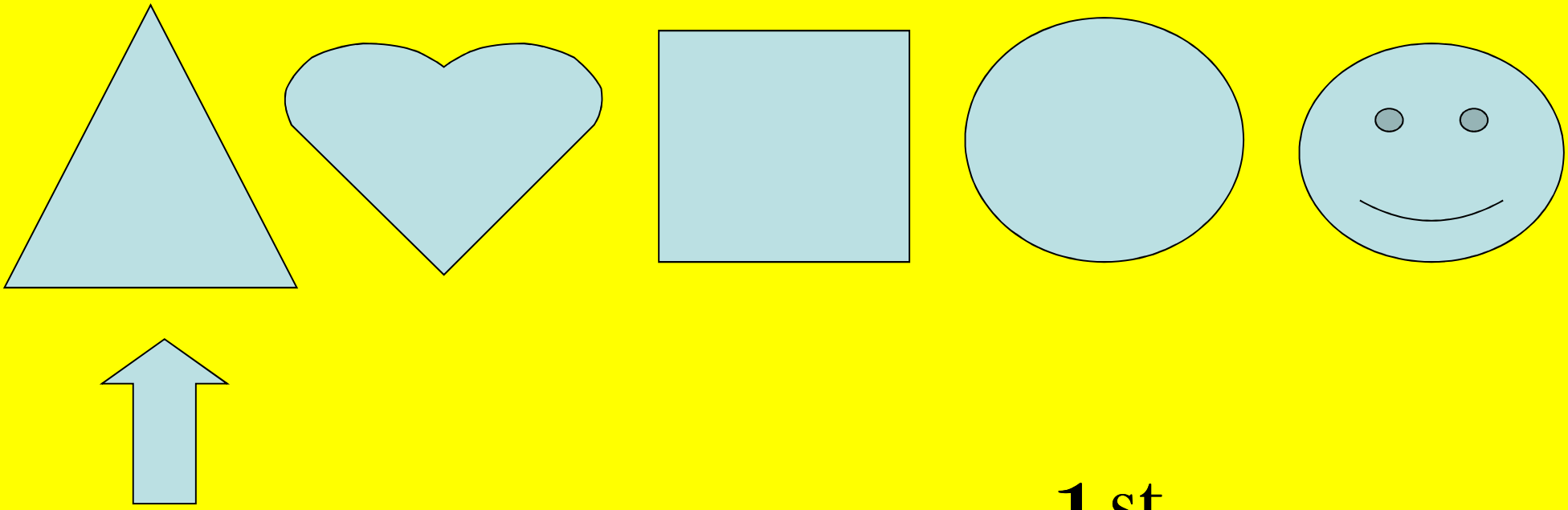

Look at the arrow. What position is the triangle in?

The triangle is in first, 1st, position.

Look at the arrow. What position is the heart in?

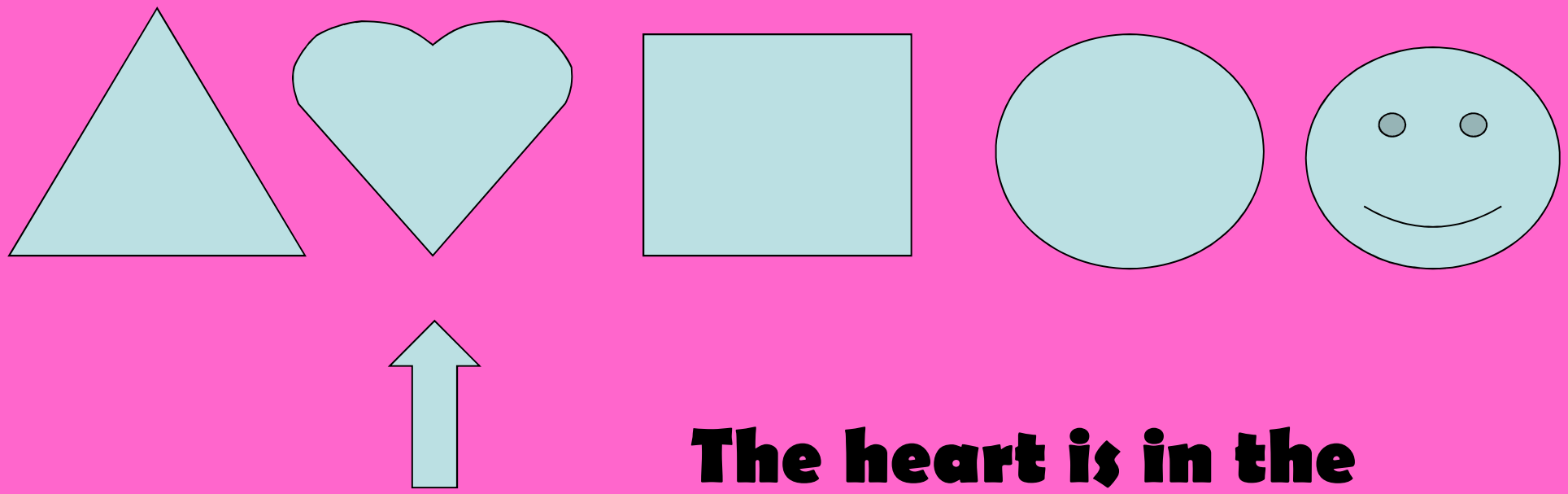

The heart is in the second, 2nd, position.

Look at the arrow. What position is the square in?

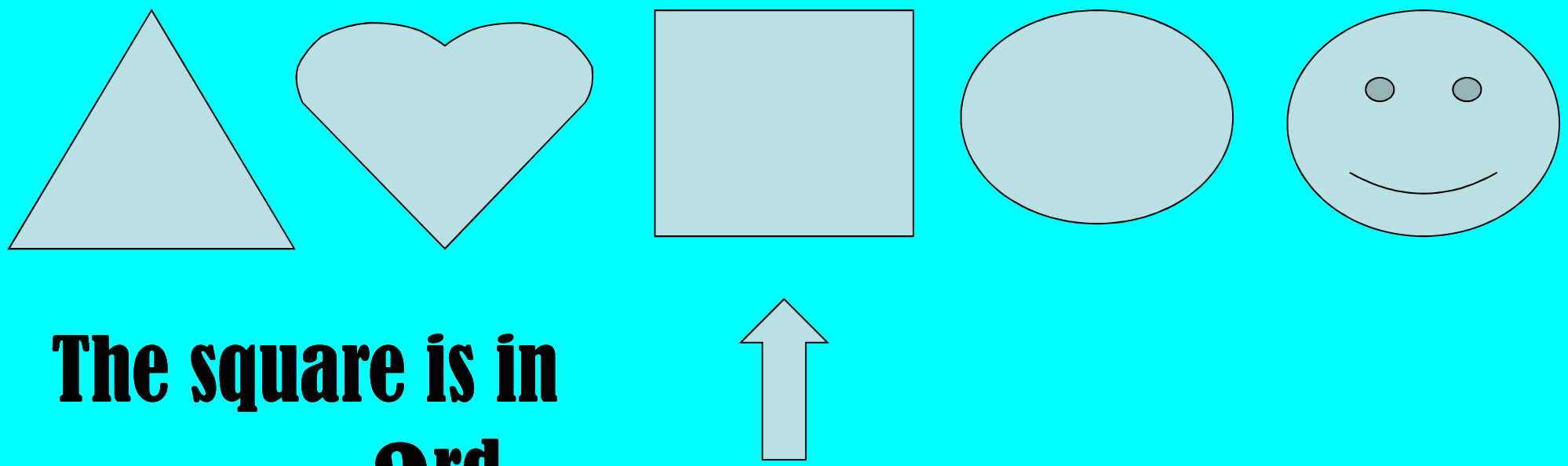

The square is in the third, 3rd, position.

Look at the circle. What position is the circle in?

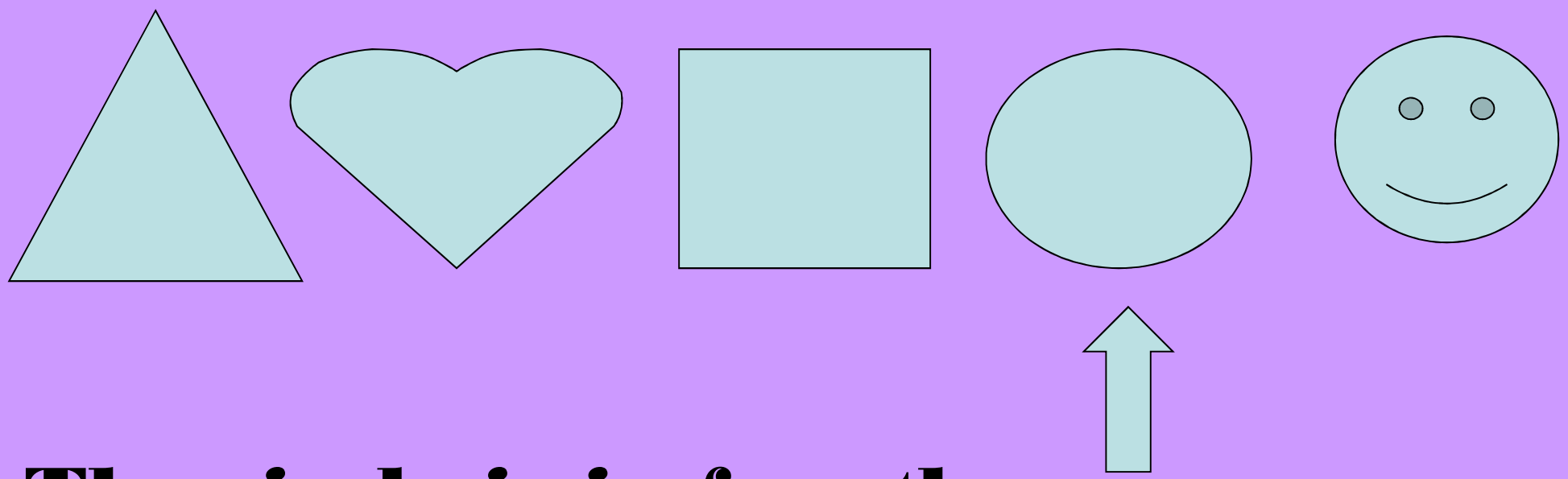

The circle is in fourth, 4th, position.

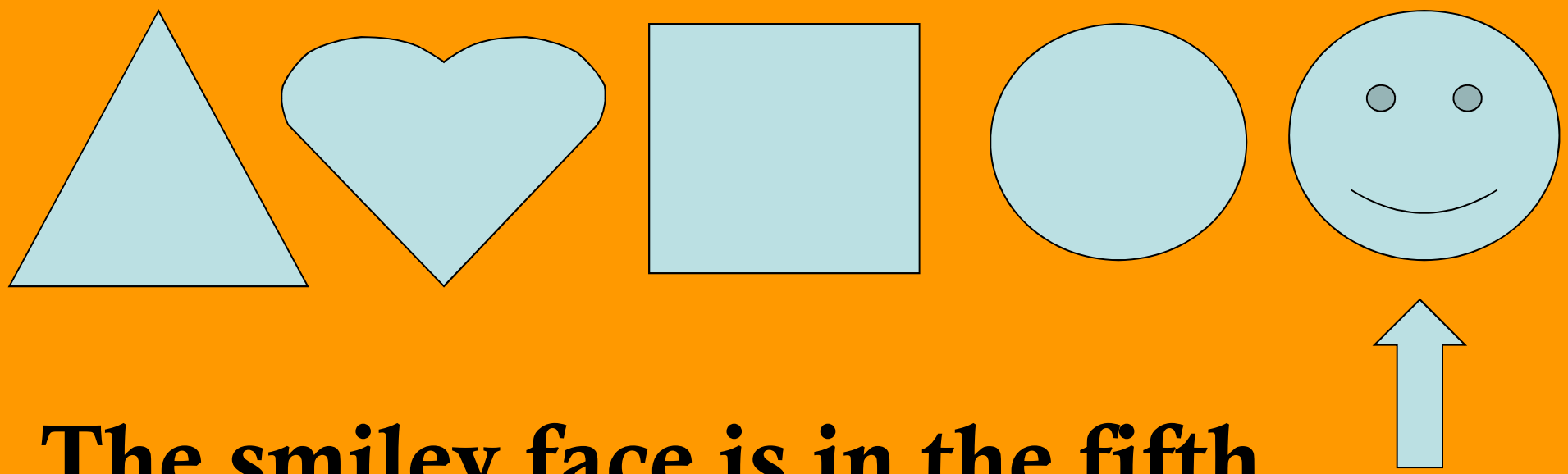

Look at the smiley face. What position is the smiley face in?

The smiley face is in the fifth, 5th, position.

Now, You have done such a great job! Let us move some objects around.

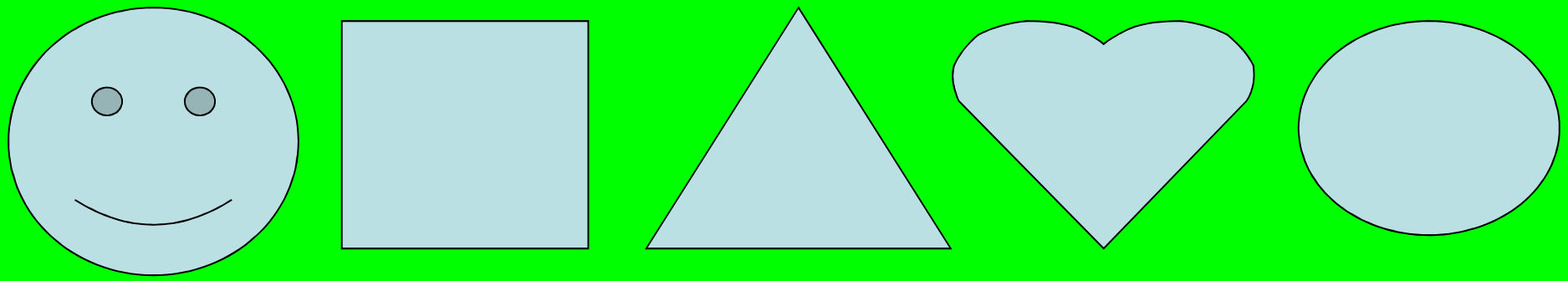

Look at the arrow. Can you tell me the position that the triangle is in?

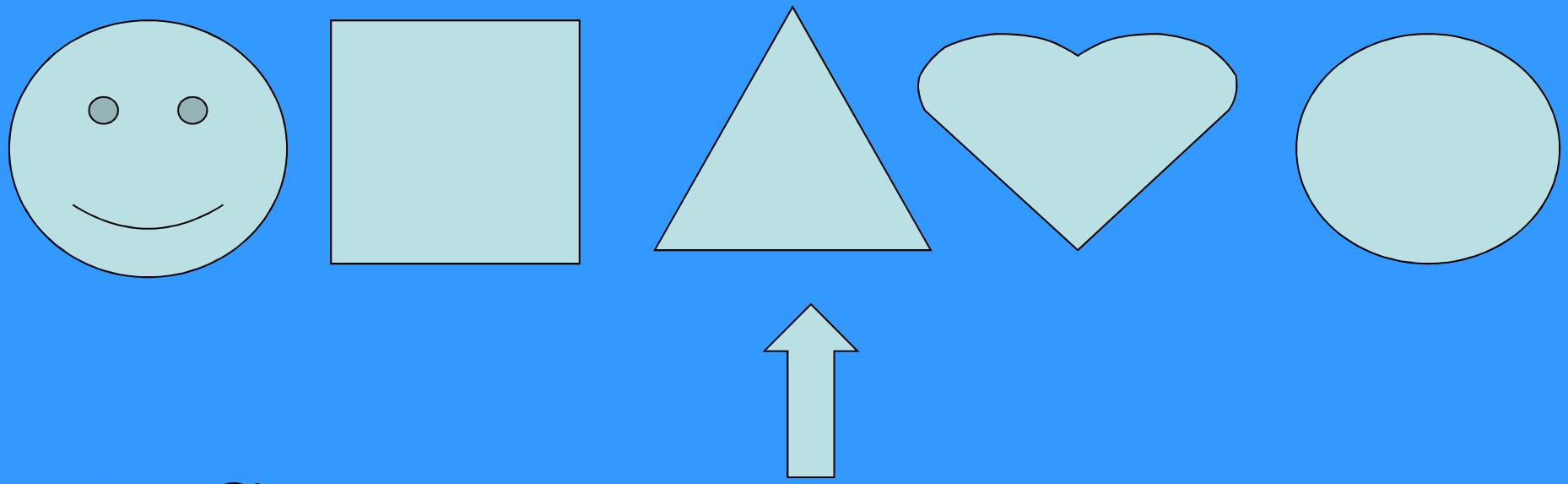

YES, you are correct! The triangle is in the third, 3rd, position.

Look at the arrow. Can you tell me the position that the circle is in?

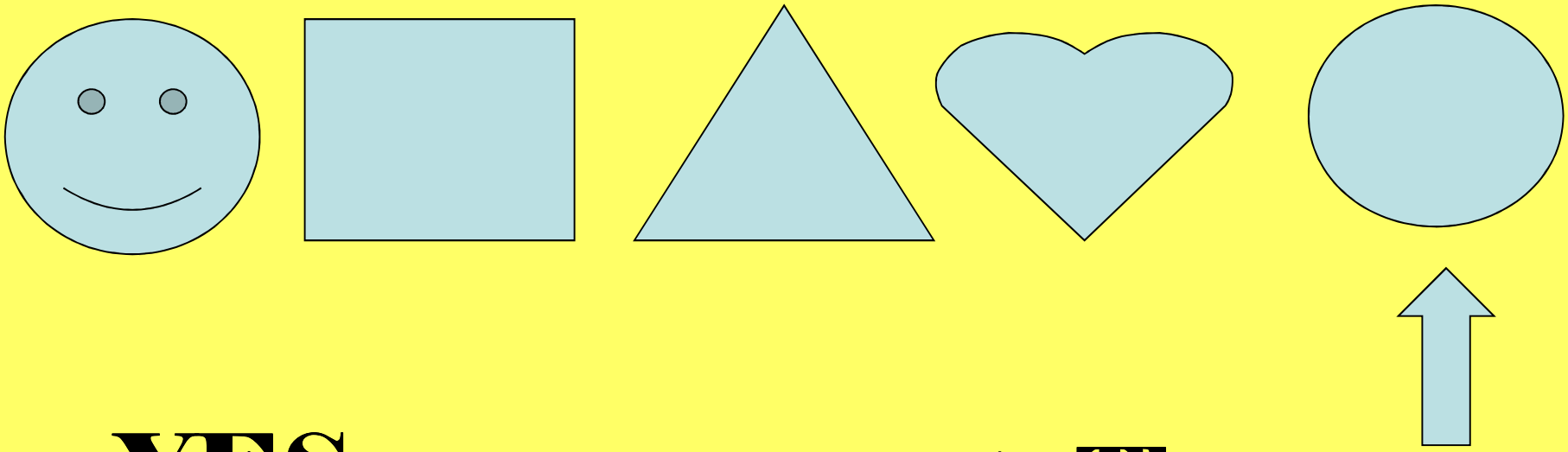

YES, you are correct. The circle is in the fifth, 5th, position.

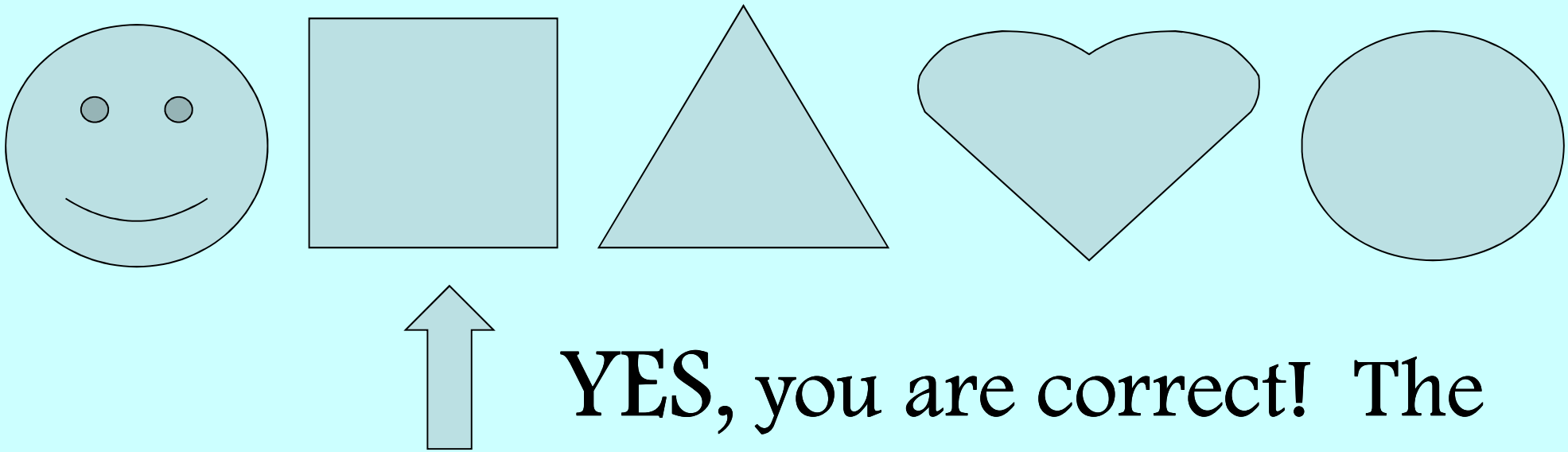

Look at the arrow. What position is the square in?

YES, you are correct! The square is in the second, 2nd, position.

GREAT JOB!

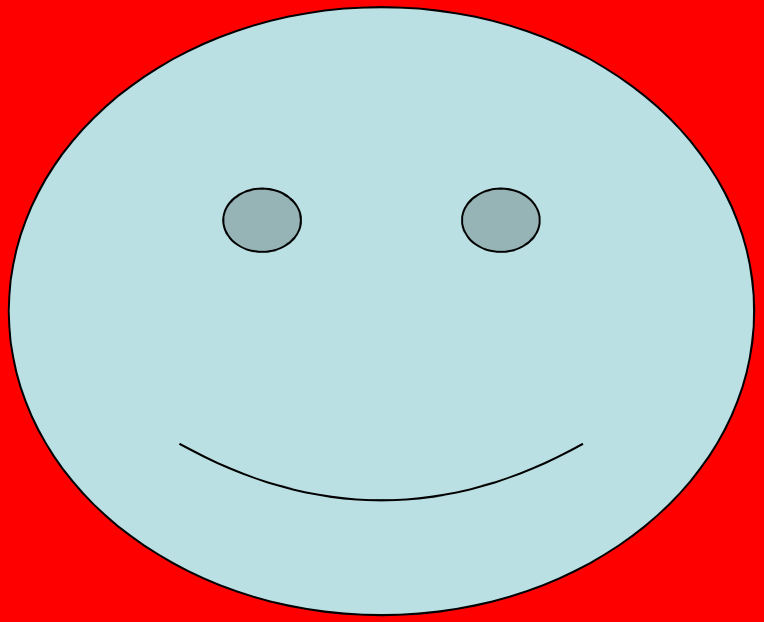